Multiples of 10

1 Complete the number tracks.

a)

60	70				110				

b)

			30	40			70	

2 Complete the number lines.

a)

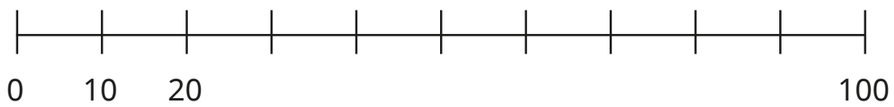

b)

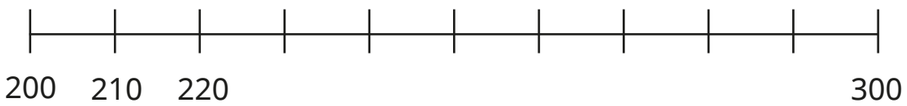

c)

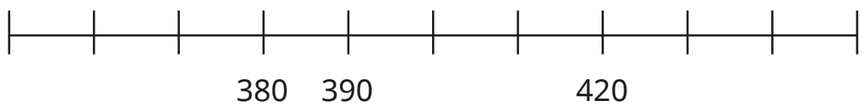

3 Use the ten frames to complete the multiplications.

a)

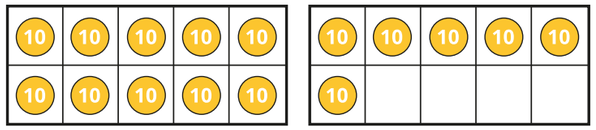

16 × 10 = ☐

10 × 10 = ☐ 6 × 10 = ☐

b)

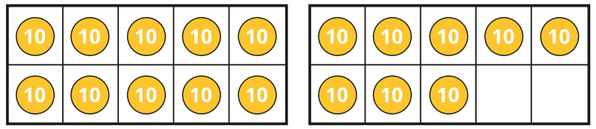

18 × 10 = ☐

10 × 10 = ☐ 8 × 10 = ☐

c)

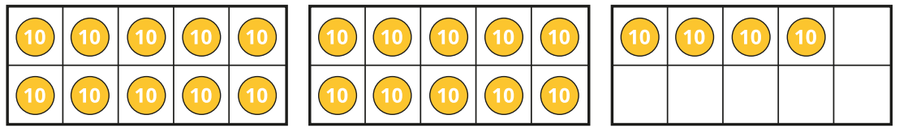

24 × 10 = ☐

10 × 10 = ☐ 10 × 10 = ☐ 4 × 10 = ☐

d)

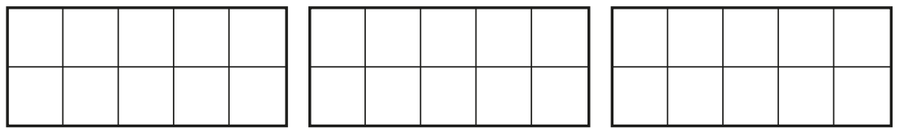

27 × 10 = ☐

© White Rose Maths 2022

4

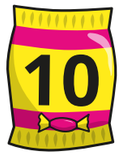

Sweets are sold in packets of 10

How many sweets are there in 18 packets?

5

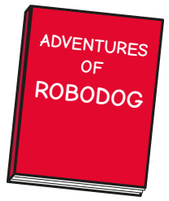

Huan reads 10 pages of his book every day.

How many pages will he read in 31 days?

6 Which numbers are multiples of 10?

Tick your answers.

50	55	700	120	243
510	806	302	90	670

How do you know?

7 Complete the calculations.

a) 42 × 10 = ☐

b) 21 × 10 = ☐

c) 10 × 35 = ☐

d) ☐ = 28 × 10

e) ☐ = 10 × 83

f) 4 × 3 × 10 = ☐

8 Fill in the missing numbers.

a) ☐ × 10 = 230

b) 71 × ☐ = 710

c) 10 × ☐ = 580

d) 910 = 10 × ☐

9 Teddy saves £10 a week.

How many weeks will it take him to save £120?

10 Each card represents a number.

A	B	C	D

- A is 10 times the size of B
- B is 3 times the size of C
- C is 10 times the size of D
- D is 1 less than 4

What is each number?

A = ☐ B = ☐ C = ☐ D = ☐

© White Rose Maths 2022